Numberblocks: Number 10

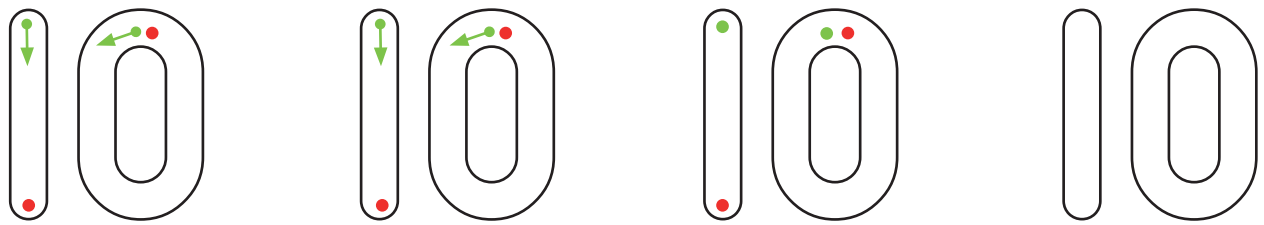

Colour in Ten.

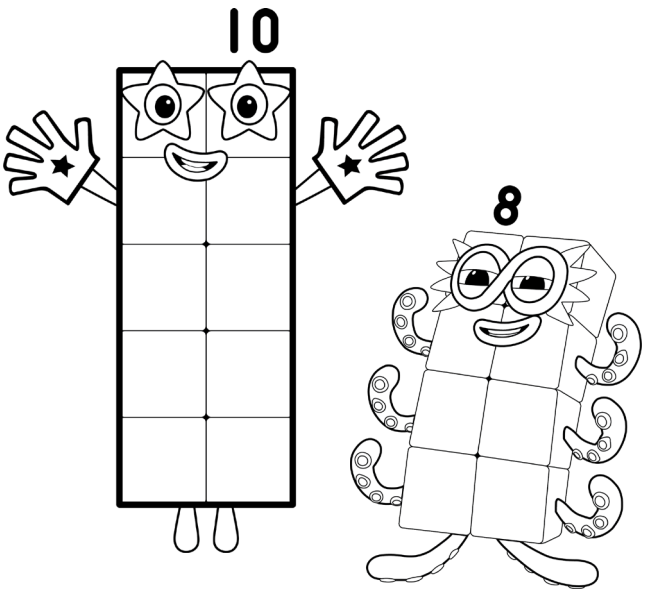

Which group of ones make 10? Circle it.

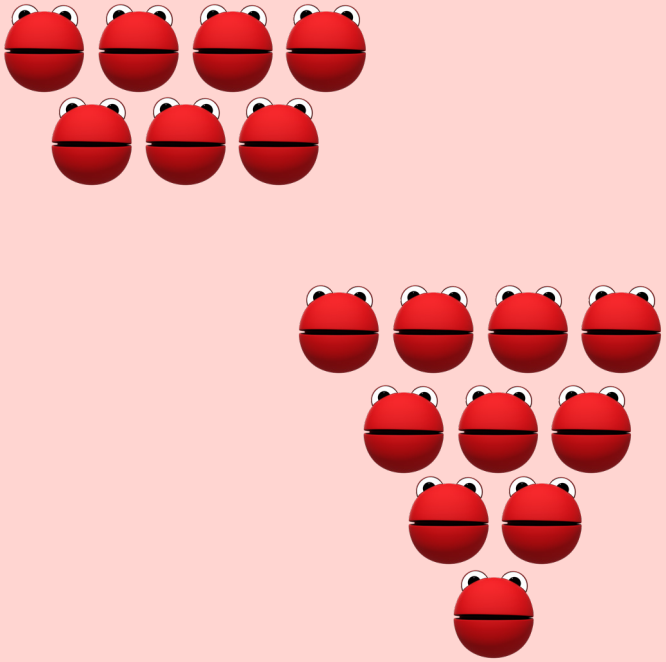

Draw **10** things in the ten-frame.

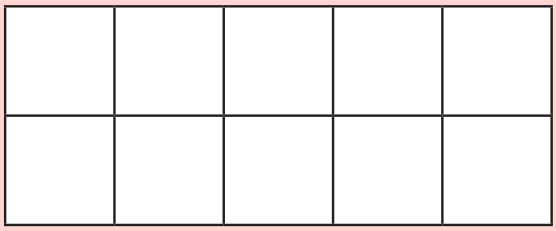

Which two dice can you add together to make **10**? Circle them.

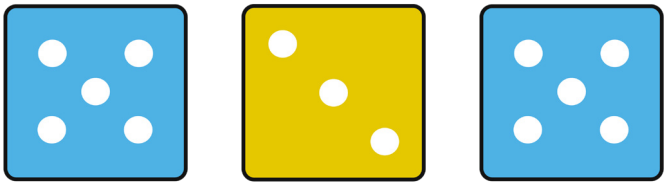

© 2020 Alphablocks Ltd. All rights reserved.